


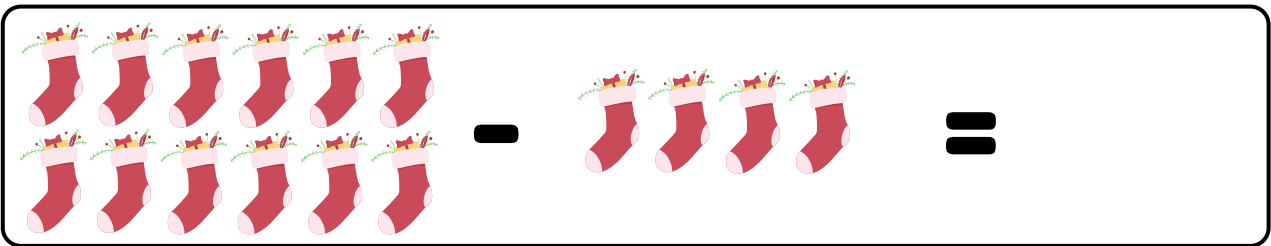
Name: \_\_\_\_\_

# Christmas Subtraction!


Find the difference in each equation. Write your answer after the equal sign.



8 Christmas trees minus 3 Christmas trees equals



10 Christmas stockings minus 4 Christmas stockings equals



5 Santa Claus figures minus 2 Santa Claus figures equals



8 Christmas sweaters minus 4 Christmas sweaters equals



10 candy canes minus 5 candy canes equals