


Name: \_\_\_\_\_


Date: \_\_\_\_\_

# FRUIT SUBTRACTION


Solve the subtraction equations below.




8 blueberries minus 3 blueberries equals a dotted line.




8 pineapples minus 3 pineapples equals a dotted line.



9 apples minus 7 apples equals a dotted line.



6 pears minus 5 pears equals a dotted line.



10 strawberries minus 6 strawberries equals a dotted line.