Name: _____ Class: _____

Subtraction

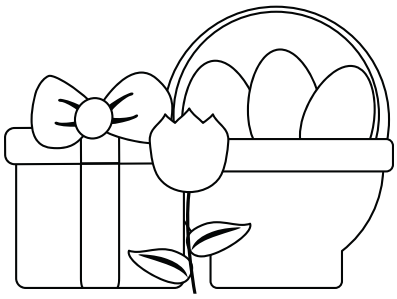

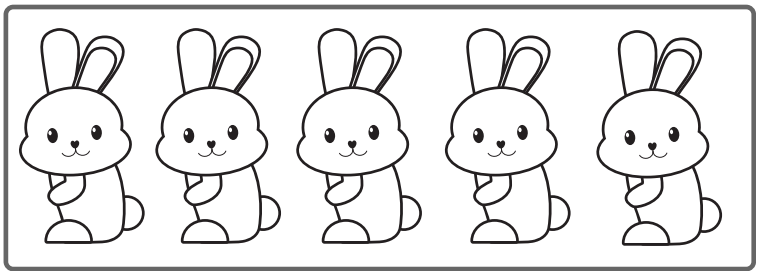

Write the answer inside the box.

5 – 2 =

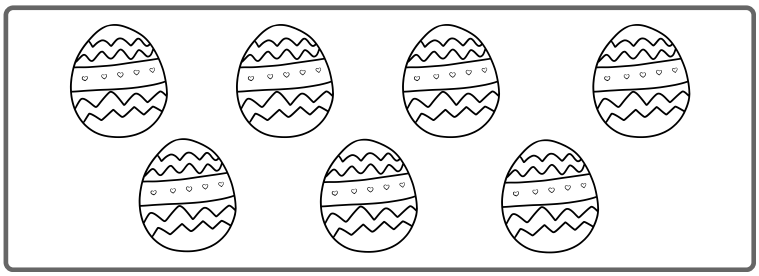

7 – 4 =

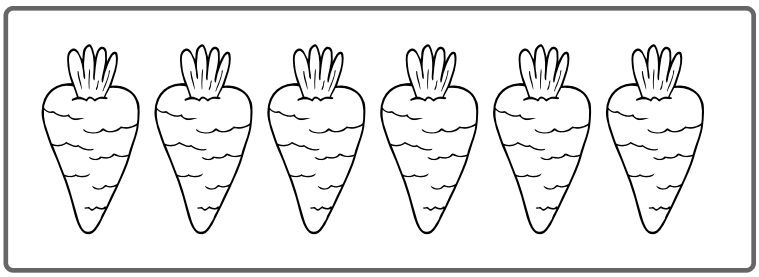

6 – 1 =

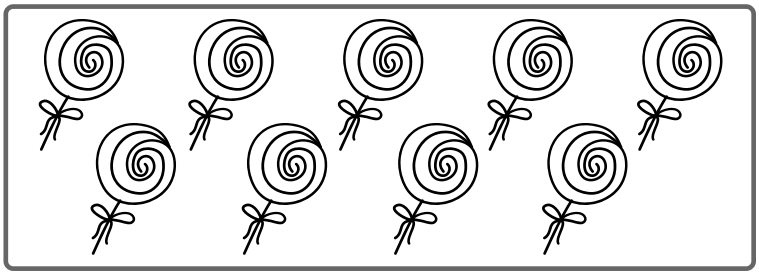

9 – 3=

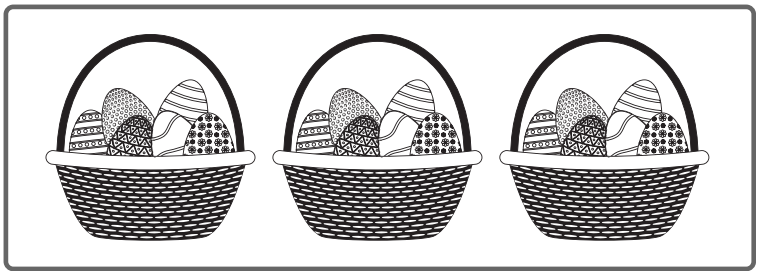

3 – 3=