Name _____ Date _____

SUBTRACTION

Subtract and write the correct answer in the box.

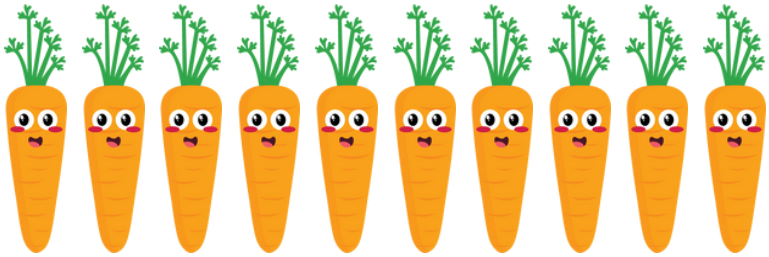	10-8 =
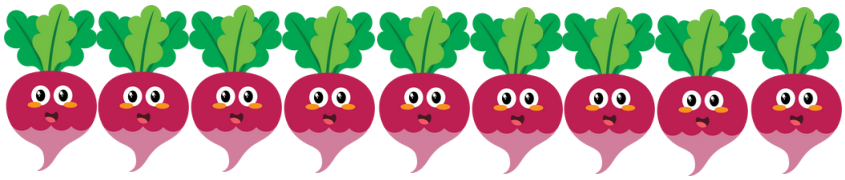	9-7 =
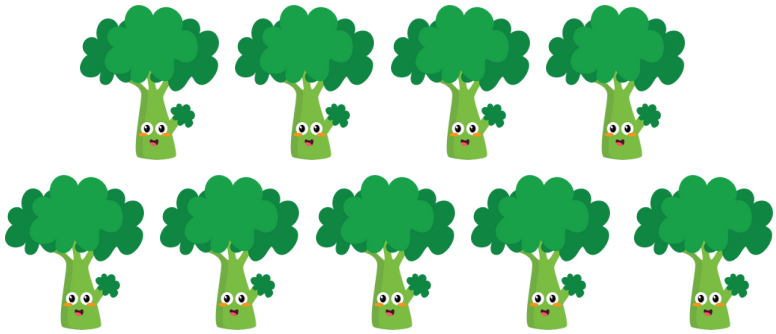	9-4 =
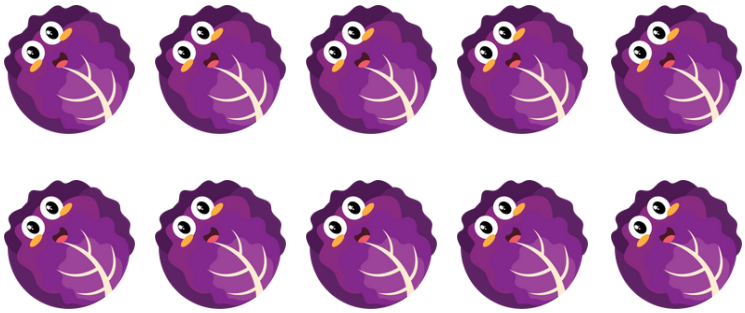	10-6 =