Name _____ Date _____

SUBTRACTION

Subtract and write the correct answer in the box.

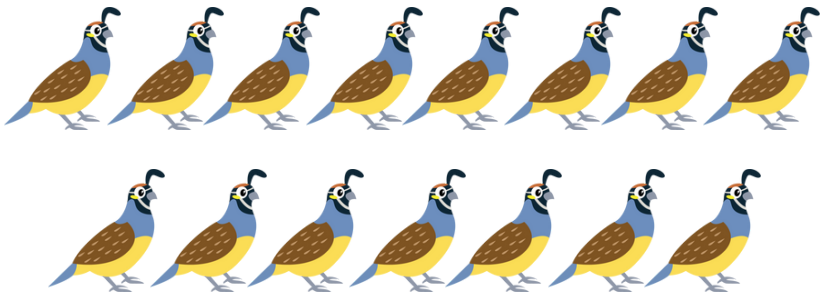	15-12 =
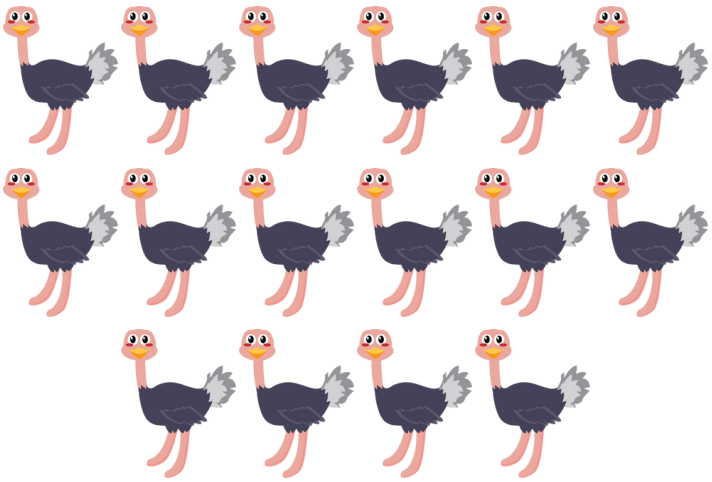	16-14 =
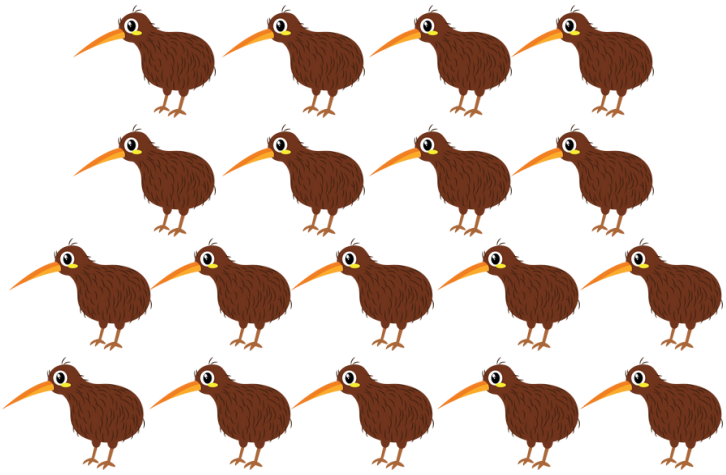	18-10 =