Name: _____

Food Take Away!

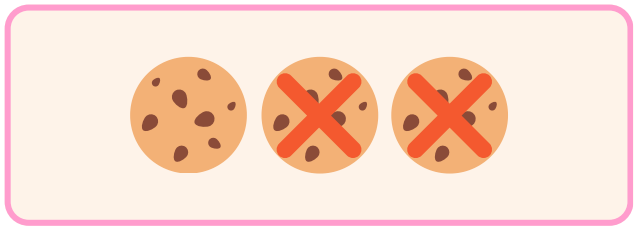

Count the cookies and complete the subtraction sentence.

3 - 2 = ☐

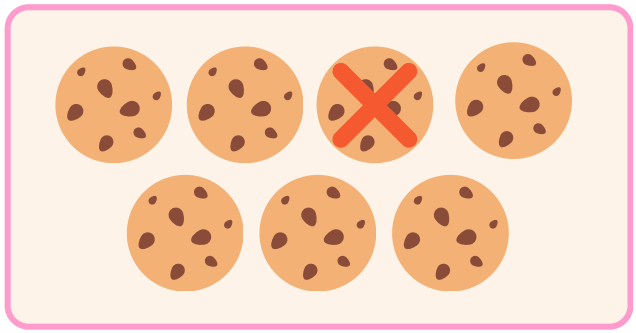

7 - 1 = ☐

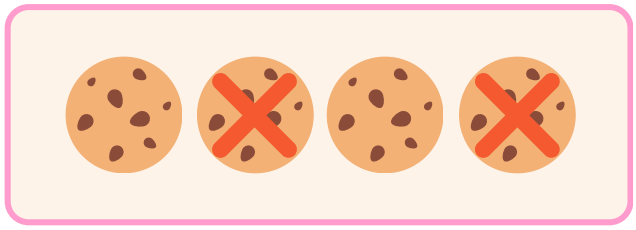

4 - 2 = ☐

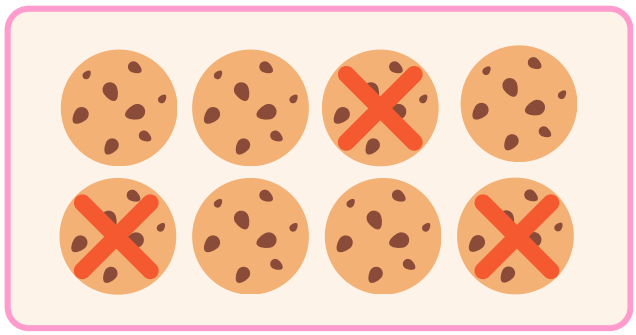

8 - 3 = ☐