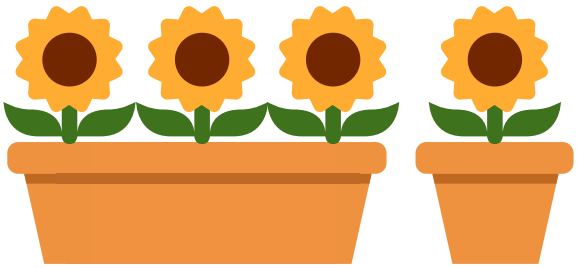

3 + 1 = ...

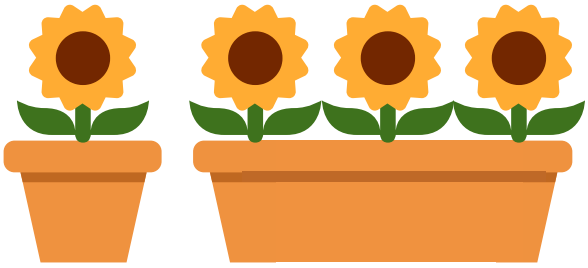

1 + 3 = ...

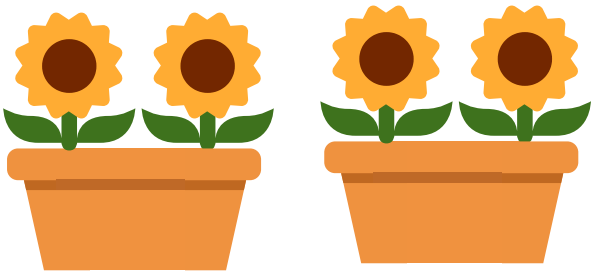

2 + 2 = ...

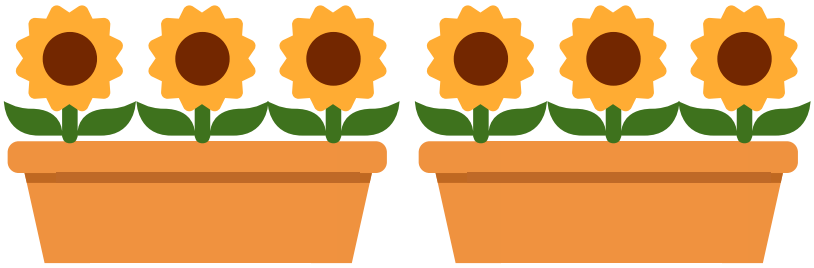

3 + 3 = ...

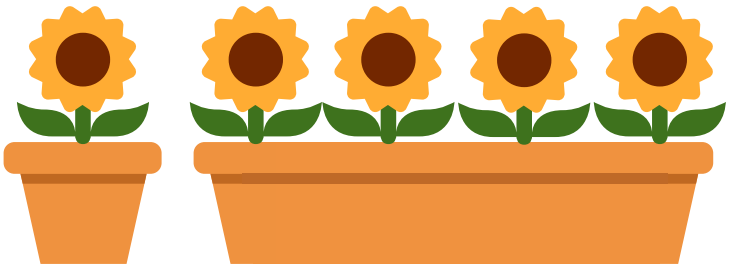

1 +4 = ...

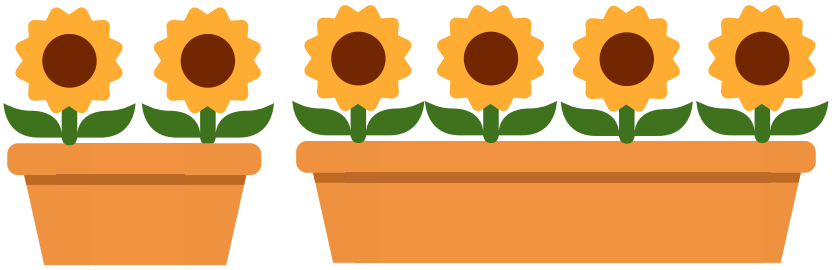

2 + 4 = ...