Name: Class:

Finger addition

Count the fingers, fill in the boxes and complete the additions.

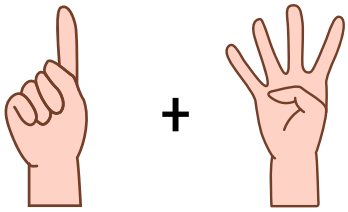

\+ \+ =

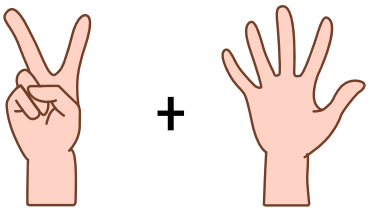

\+ \+ =

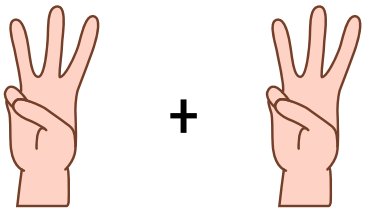

\+ \+ =

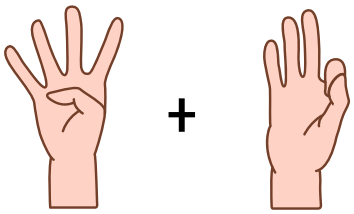

\+ \+ =

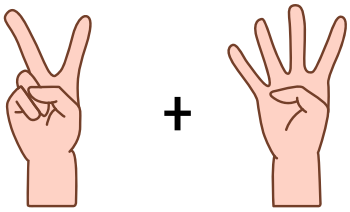

\+ \+ =

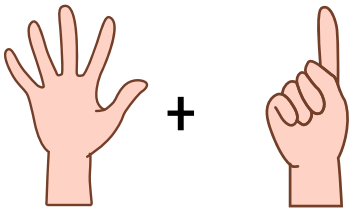

\+ \+ =

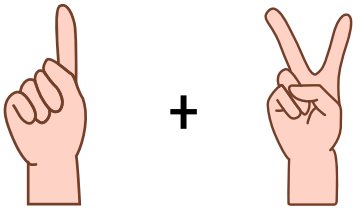

\+ \+ =

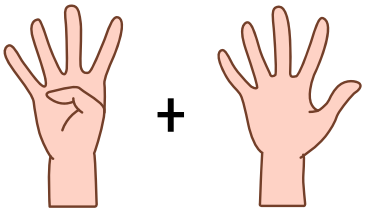

\+ \+ =