Name _____ Date _____

ADDITION TO 10

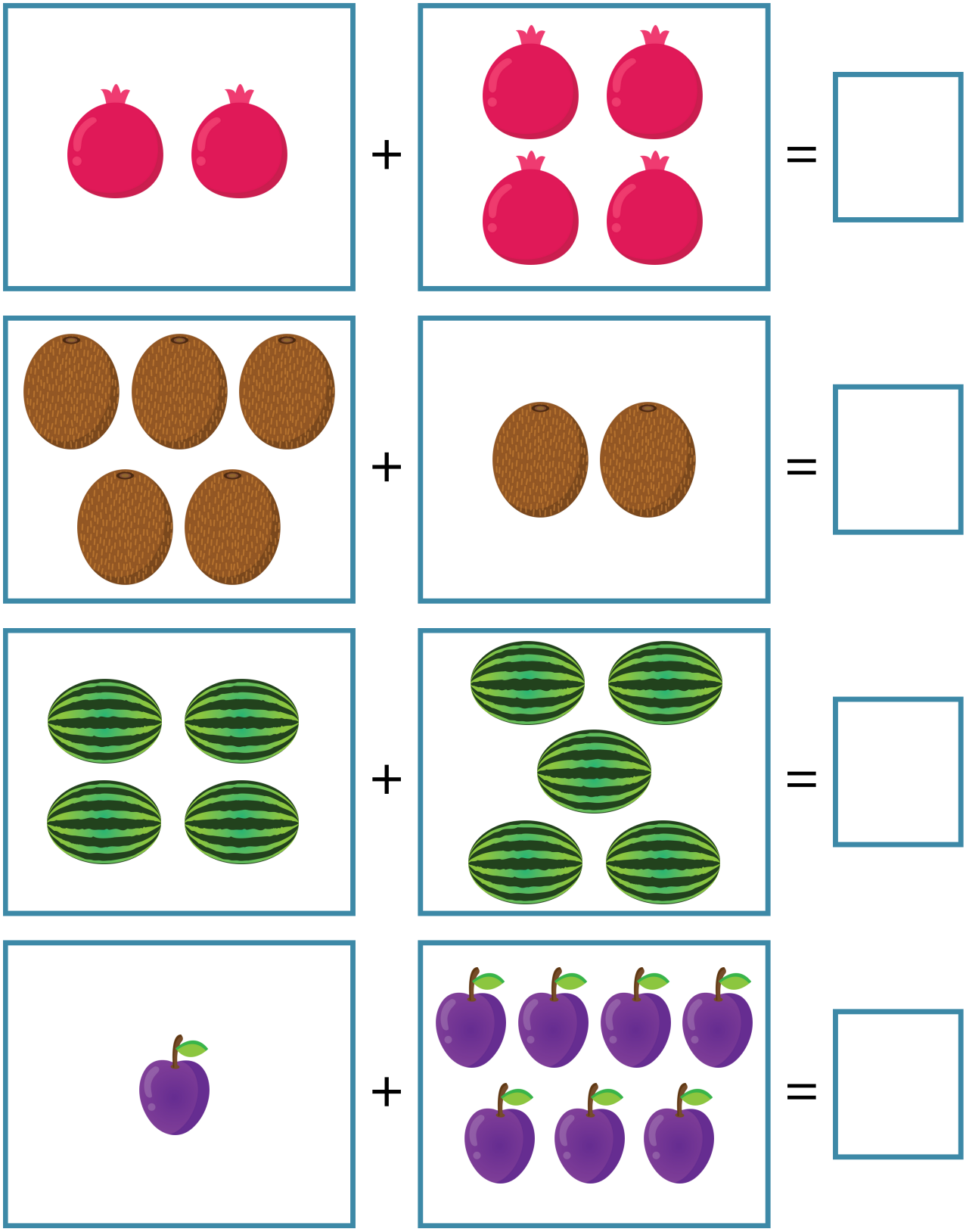

Count the pictures. Add and write the correct sum in the box.