Name _____ Date _____

ADDITION TO 15

Count the pictures. Add and write the correct sum in the box.

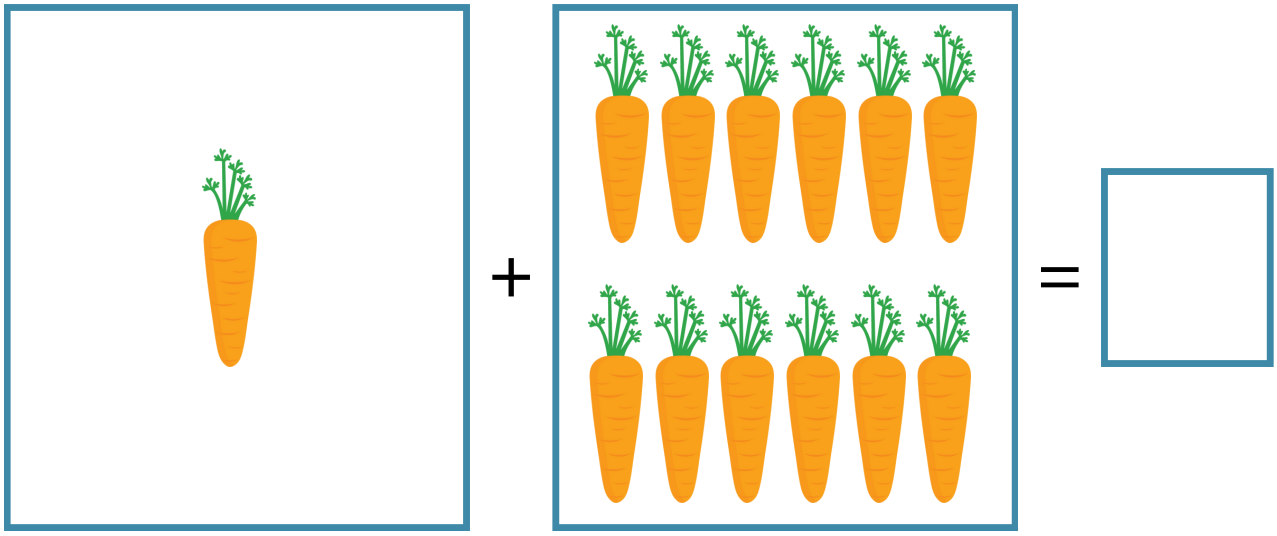

+ = ☐

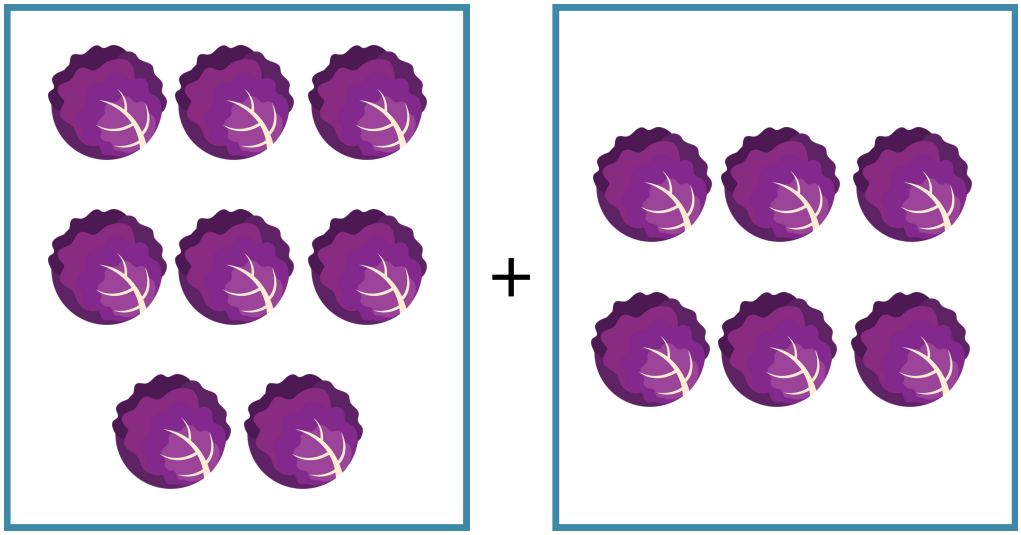

+ = ☐

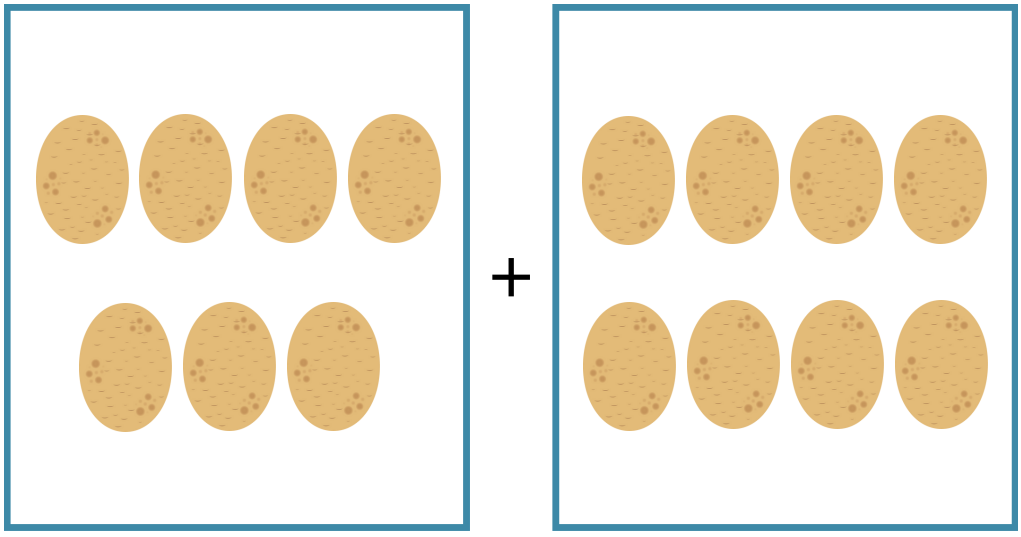

+ = ☐