Name _____ Date _____

ADDITION TO 20

Count the pictures. Add and write the correct sum in the box.

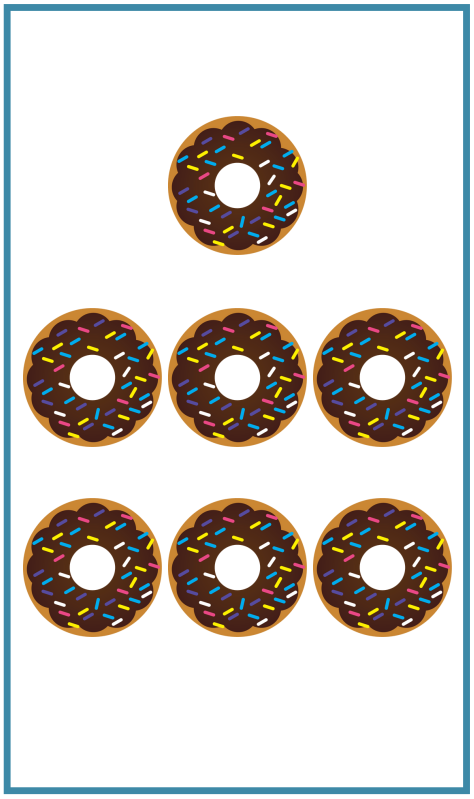

+

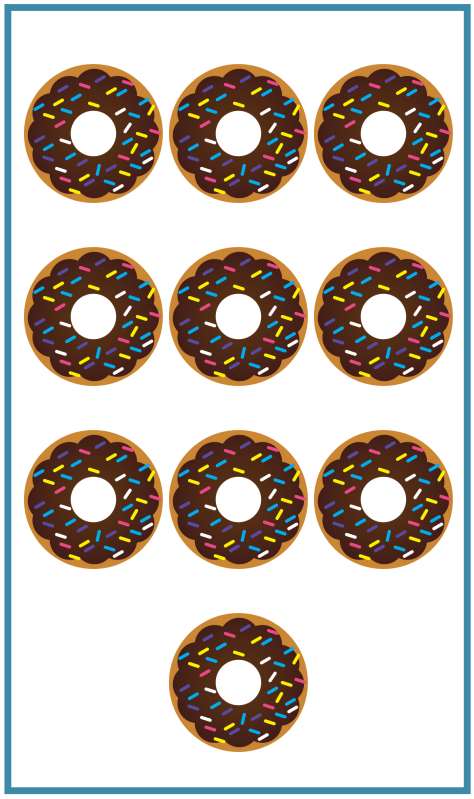

= ☐

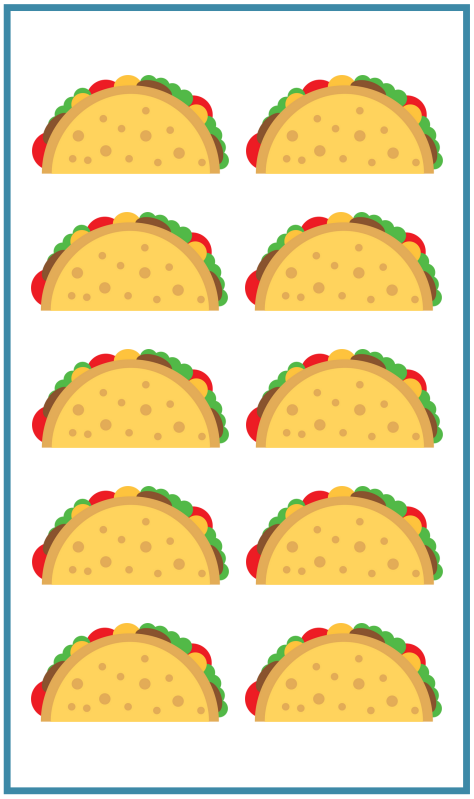

+

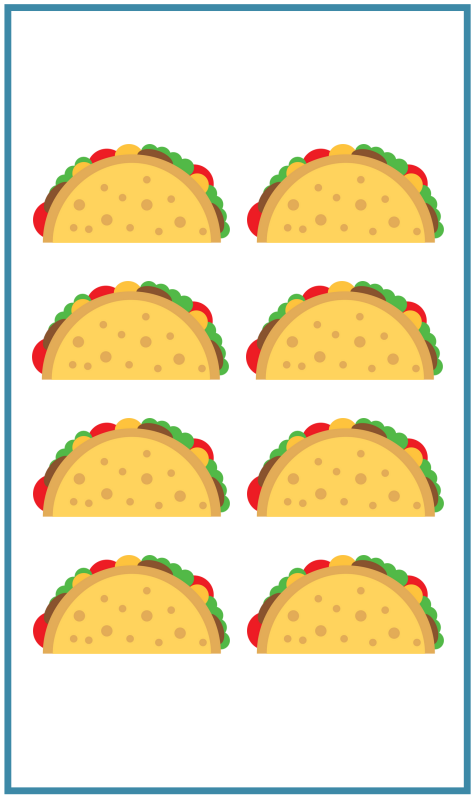

= ☐