Name _____ Date _____

SUBTRACTION

Subtract and write the correct answer in the box.

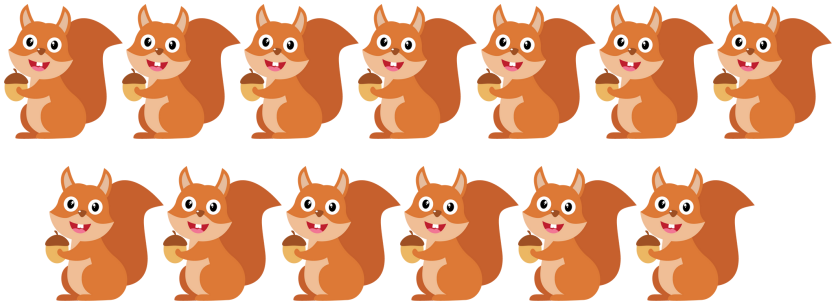	13-8 =
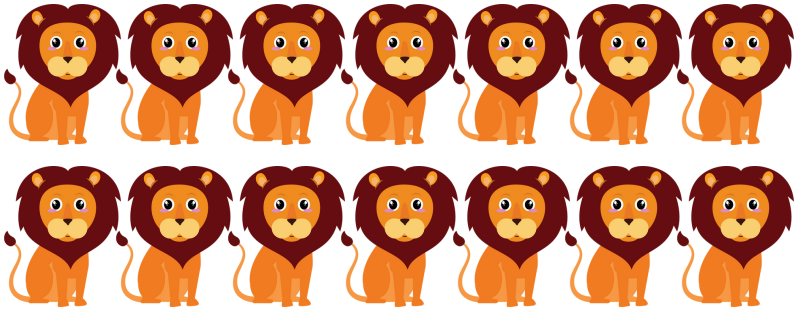	14-7 =
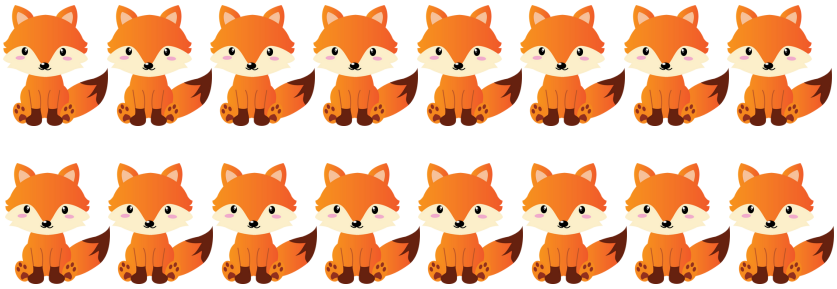	16-6 =
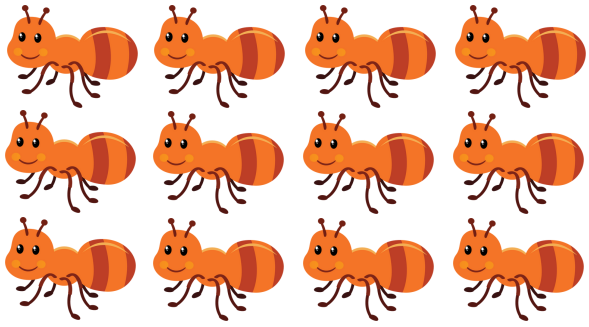	12-3 =