Name _____ Date _____

SUBTRACTION

Subtract and write the correct answer in the box.

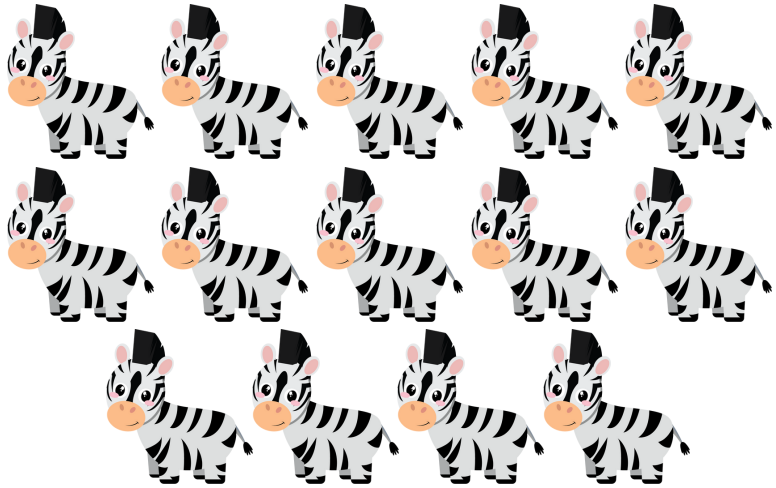	14-12 =
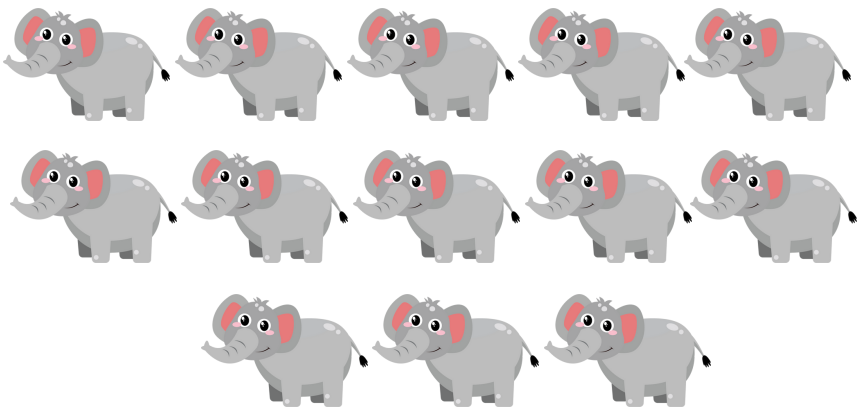	13-13 =
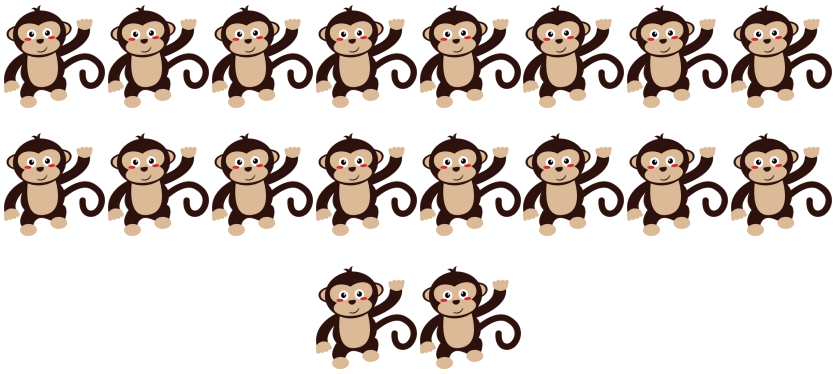	18-15 =