Name _____ Date _____

SUBTRACTION

Subtract and write the correct answer in the box.

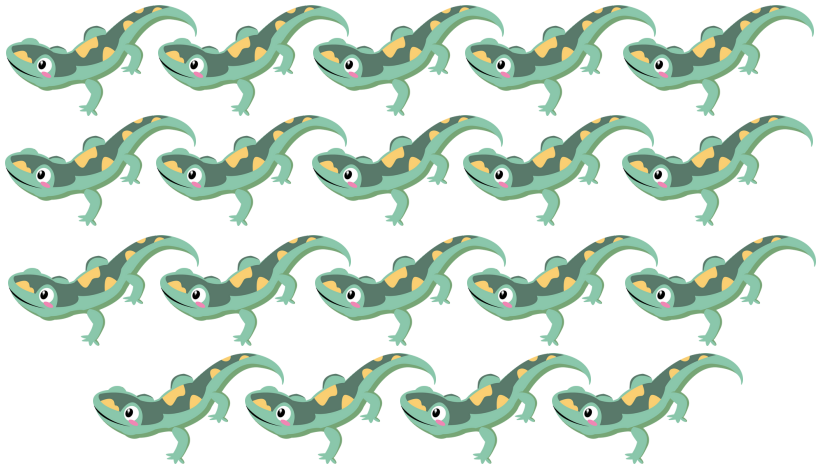	19-11 =
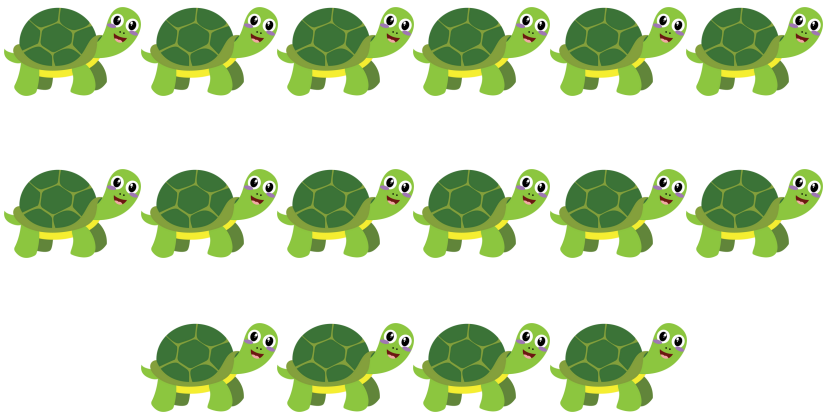	16-14 =
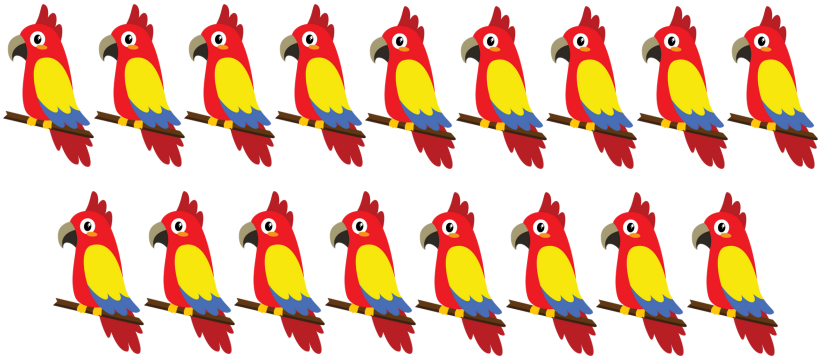	17-10 =