Name _____ Date _____

SUBTRACTION

Subtract and write the correct answer in the box.

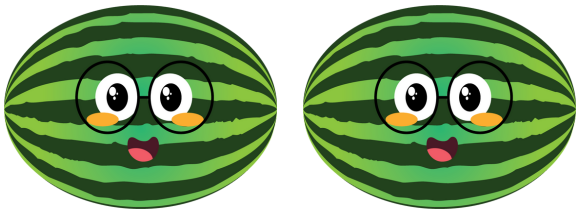	2-1 =
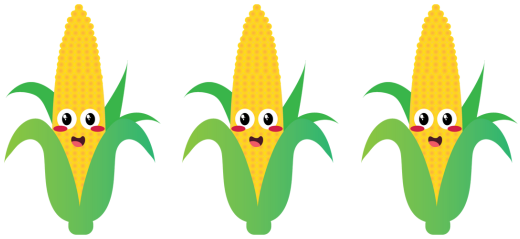	3-1 =
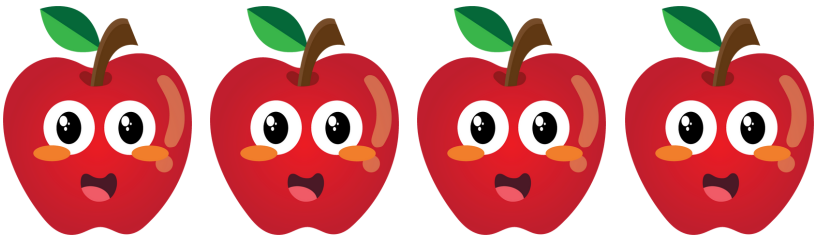	4-3 =
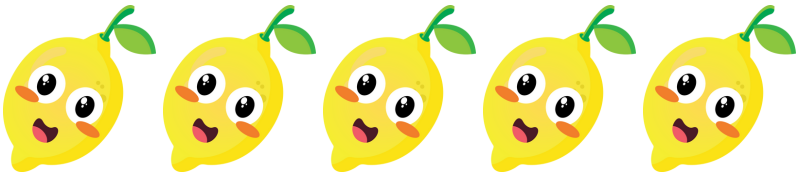	5-1 =
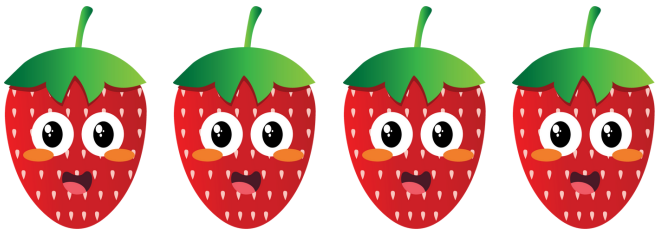	4-2 =