NAME :

DATE :

ADDITION

Count the objects then add with the numbers. Write the answer inside the box provided.

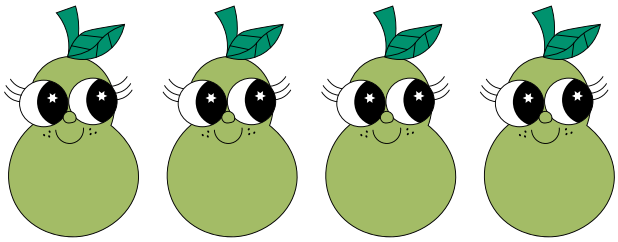

+ 3 =

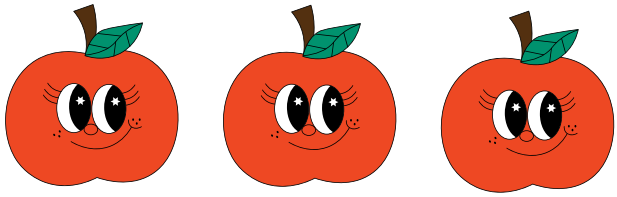

+ 2 =

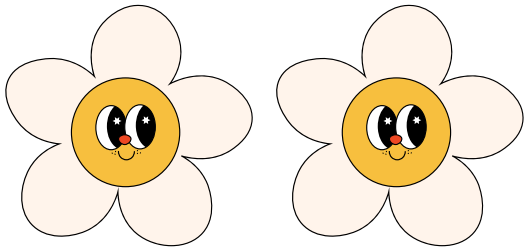

+ 4 =

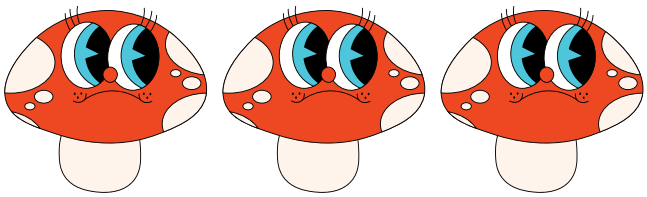

+ 1 =

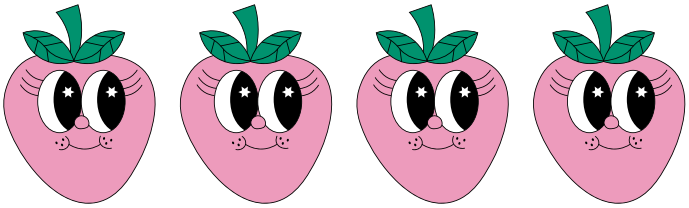

+ 5 =